Map of the Americas

I can identify the countries of North and South America.

I can identify the capital city of a country.

1.

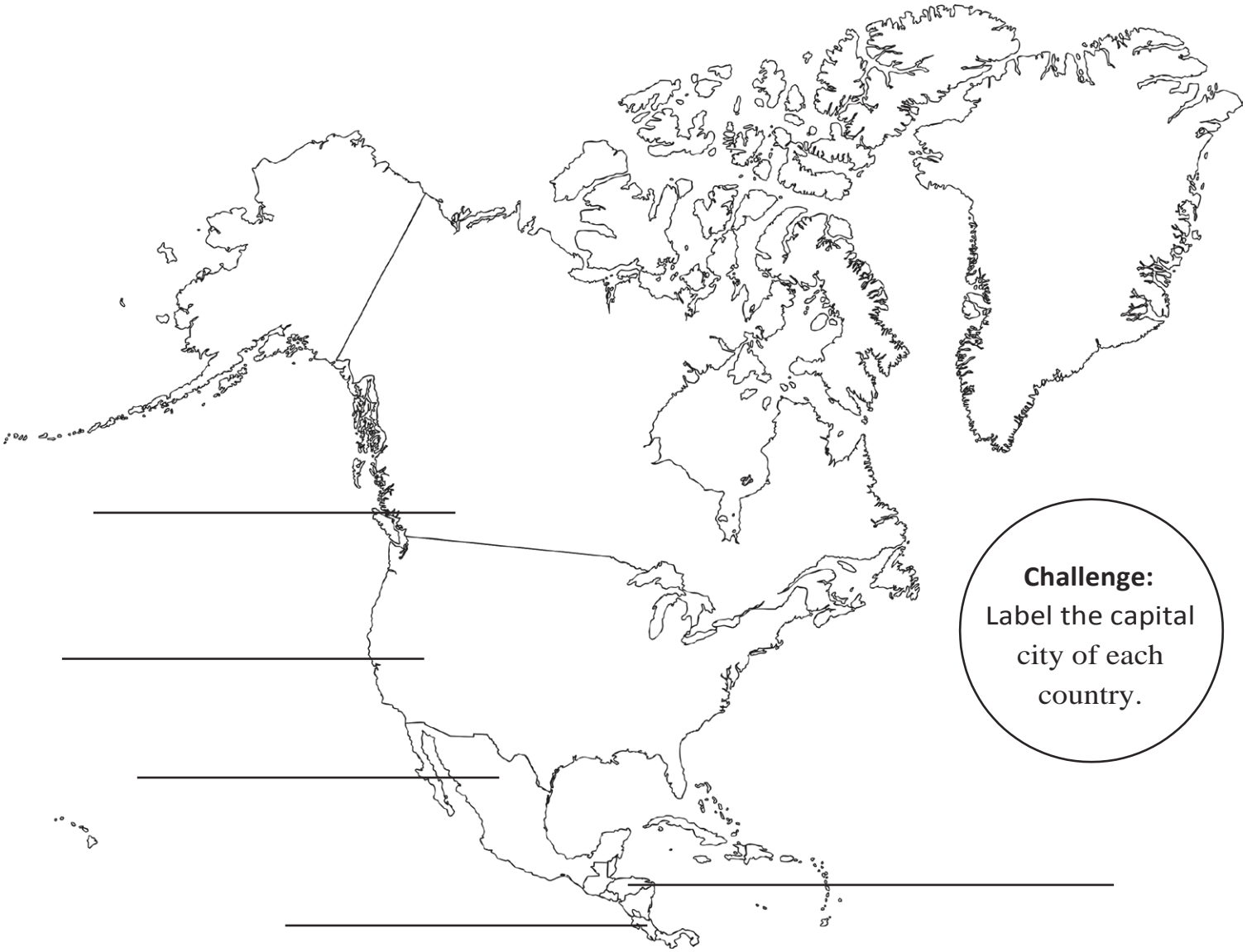

Use an atlas to help you find and label these five countries of **North America** on your map.
   Mexico, Costa Rica, USA, Canada, Honduras

Challenge:
Label the capital city of each country.

Map of the Americas

I can identify the countries of North and South America.

I can identify the capital city of a country.

2.

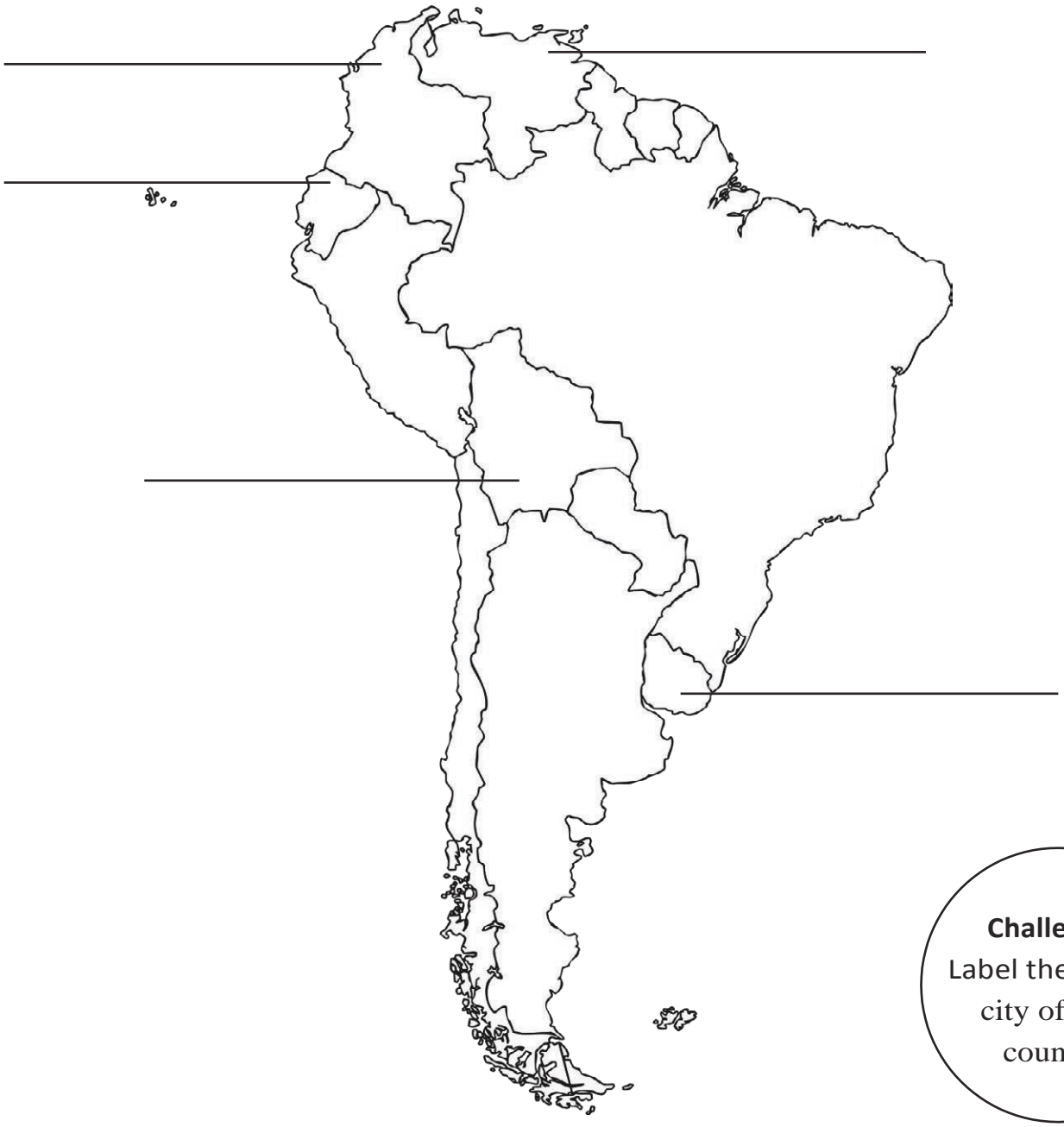

Use an atlas to help you find and label these five countries of **South America** on your map.
Uruguay, Colombia, Ecuador, Venezuela, Bolivia

Challenge:
Label the capital city of each country.

Map of the Americas **Answers**

1.

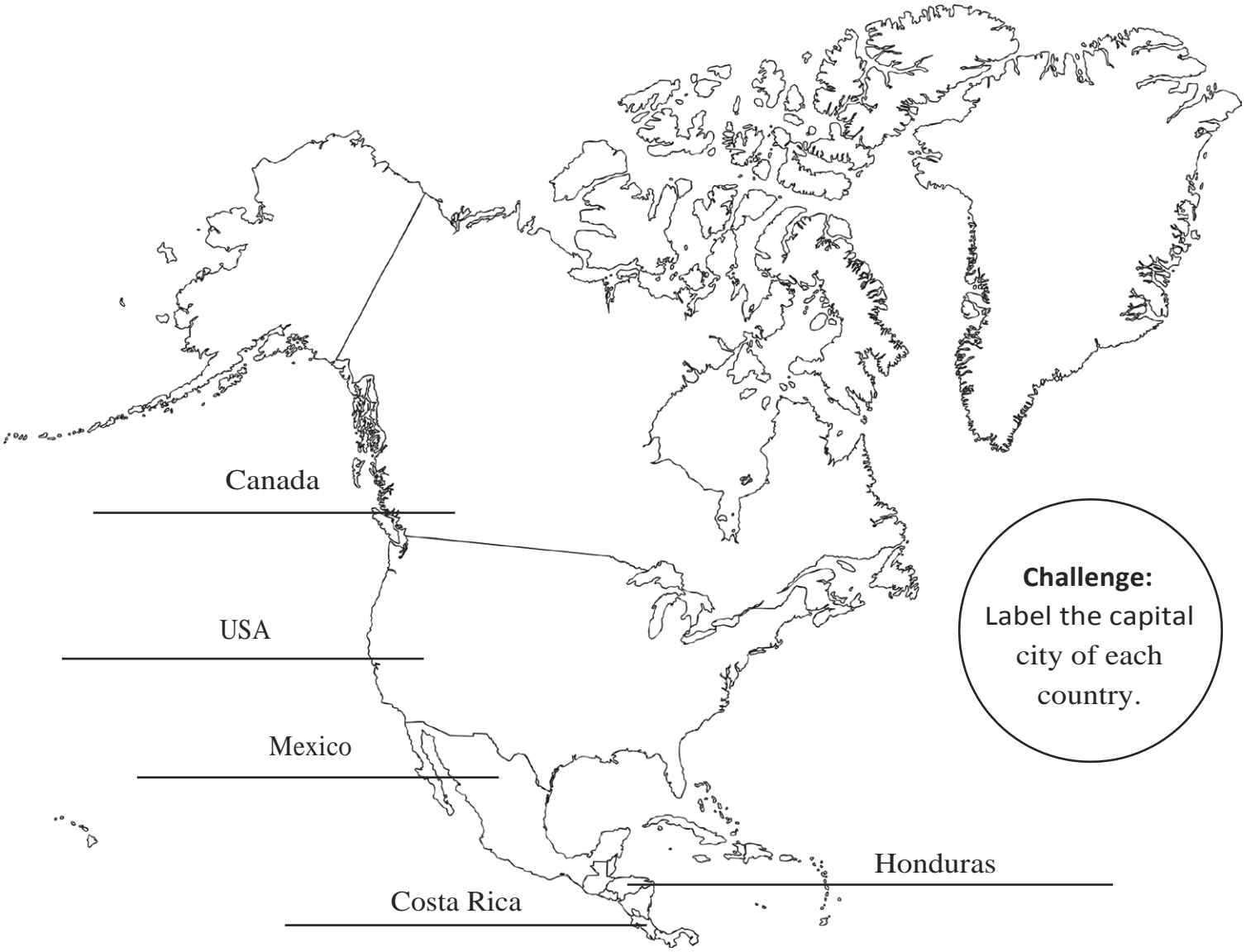

Use an atlas to help you find and label these five countries of **North America** on your map.
   Mexico, Costa Rica, USA, Canada, Honduras

Challenge:
Label the capital city of each country.

Challenge Answers

Canada - ***Ottawa***

USA – ***Washington DC***

Mexico – ***Mexico City***

Costa Rica - ***San José***

Honduras - ***Tegucigalpa***

Map of the Americas **Answers**

2.

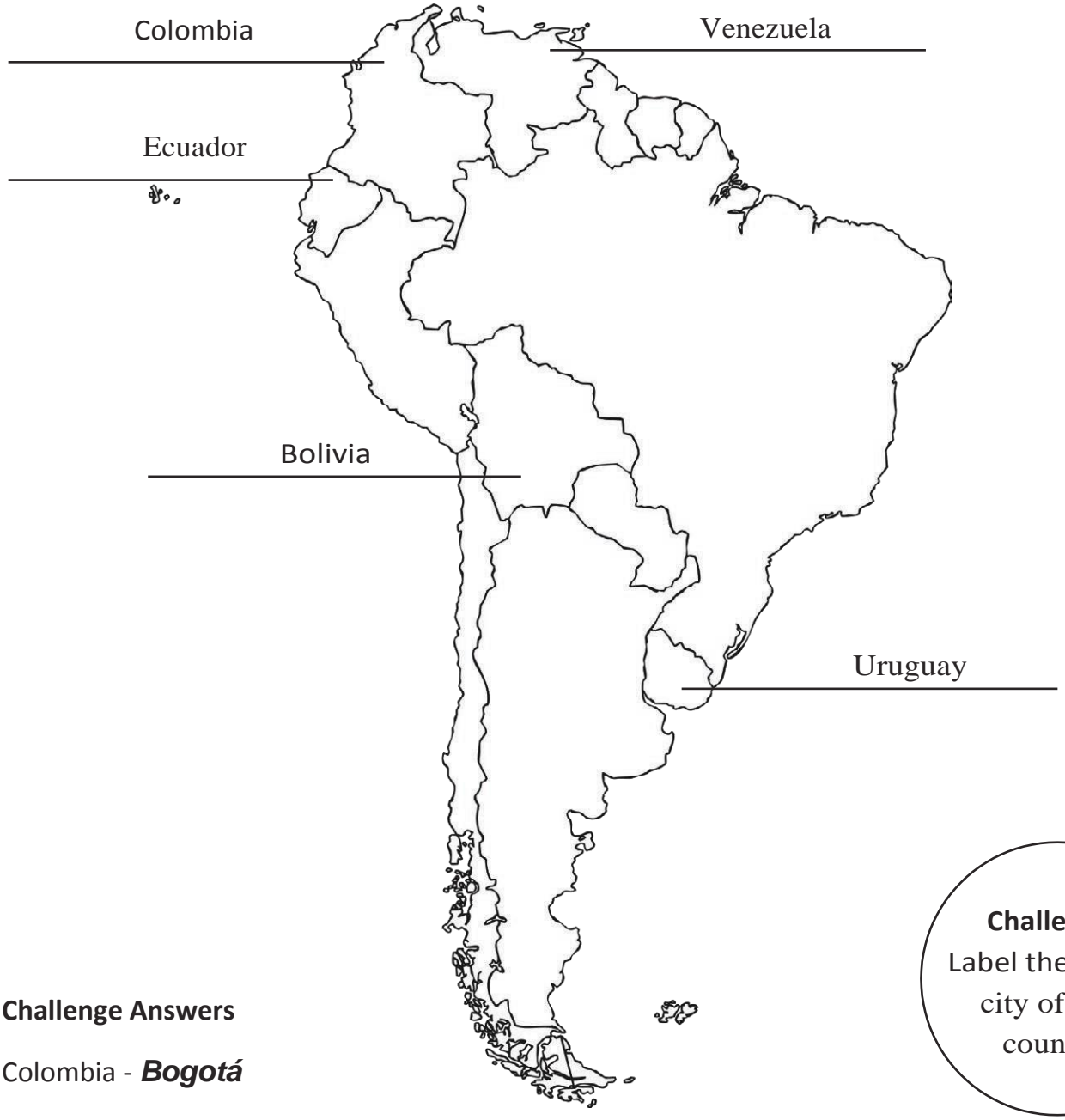

Use an atlas to help you find and label these five countries of **South America** on your map.
   Uruguay, Colombia, Ecuador, Venezuela, Bolivia

Challenge:
Label the capital city of each country.

Challenge Answers

Colombia - ***Bogotá***

Venezuela – ***Caracas***

Ecuador – ***Quito***

Bolivia - ***Sucre (Also accept La Paz (De Facto Capital))***

Uruguay - ***Montevideo***

Map of the Americas

I can identify the countries of North and South America.

I can identify the capital city of a country.

1.

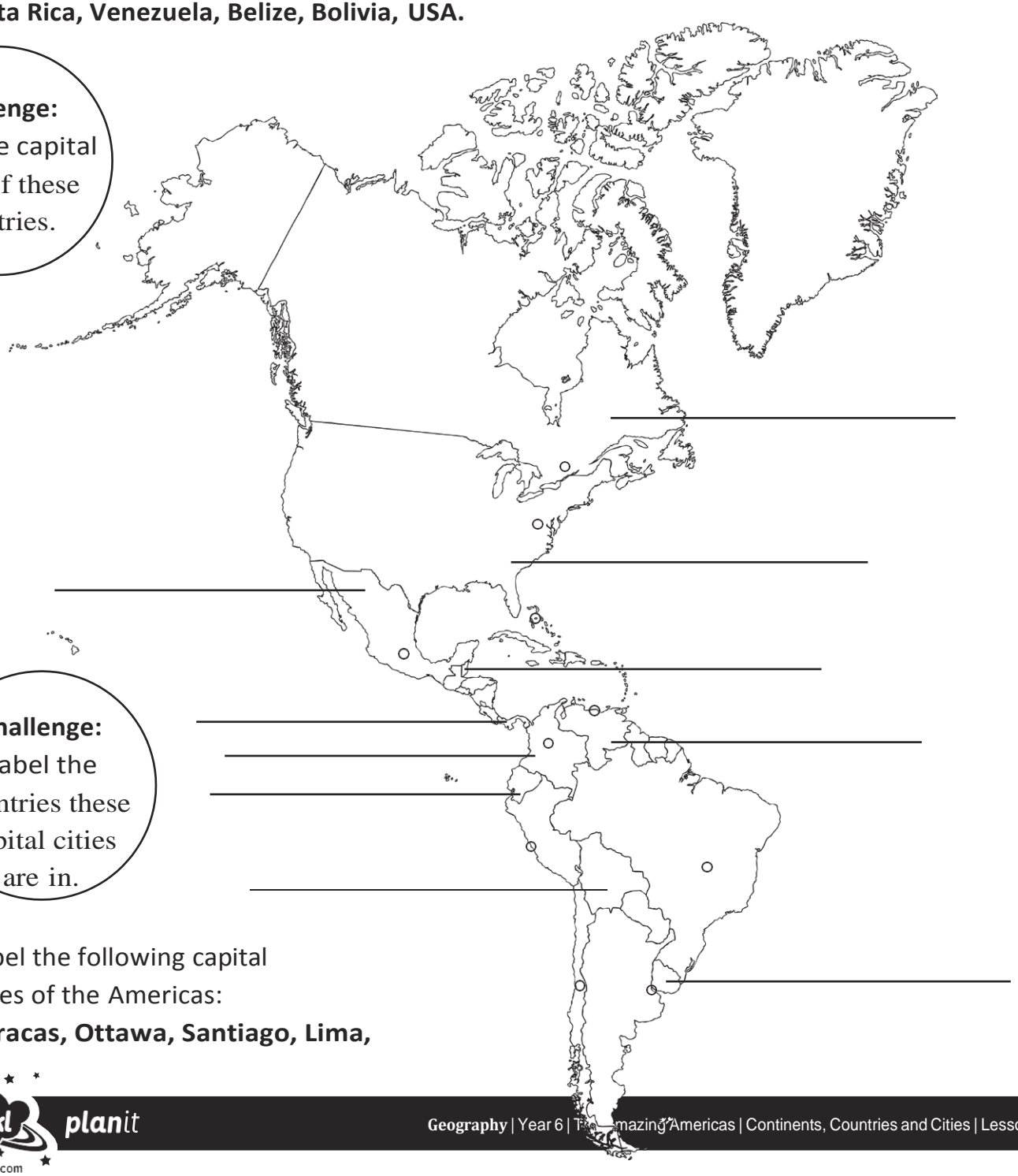

Label the following countries of the Americas:
   Uruguay, Canada, Mexico, Colombia, Ecuador, Costa Rica, Venezuela, Belize, Bolivia, USA.

Challenge: Label the capital cities of these countries.

Challenge: Label the countries these capital cities are in.

2. Label the following capital cities of the Americas:
   Caracas, Ottawa, Santiago, Lima,

Map of the Americas

Mexico City, Washington DC, Brasilia,
Nassau, Bogata, Buenos Aires.

Map of the Americas **Answers**

1.

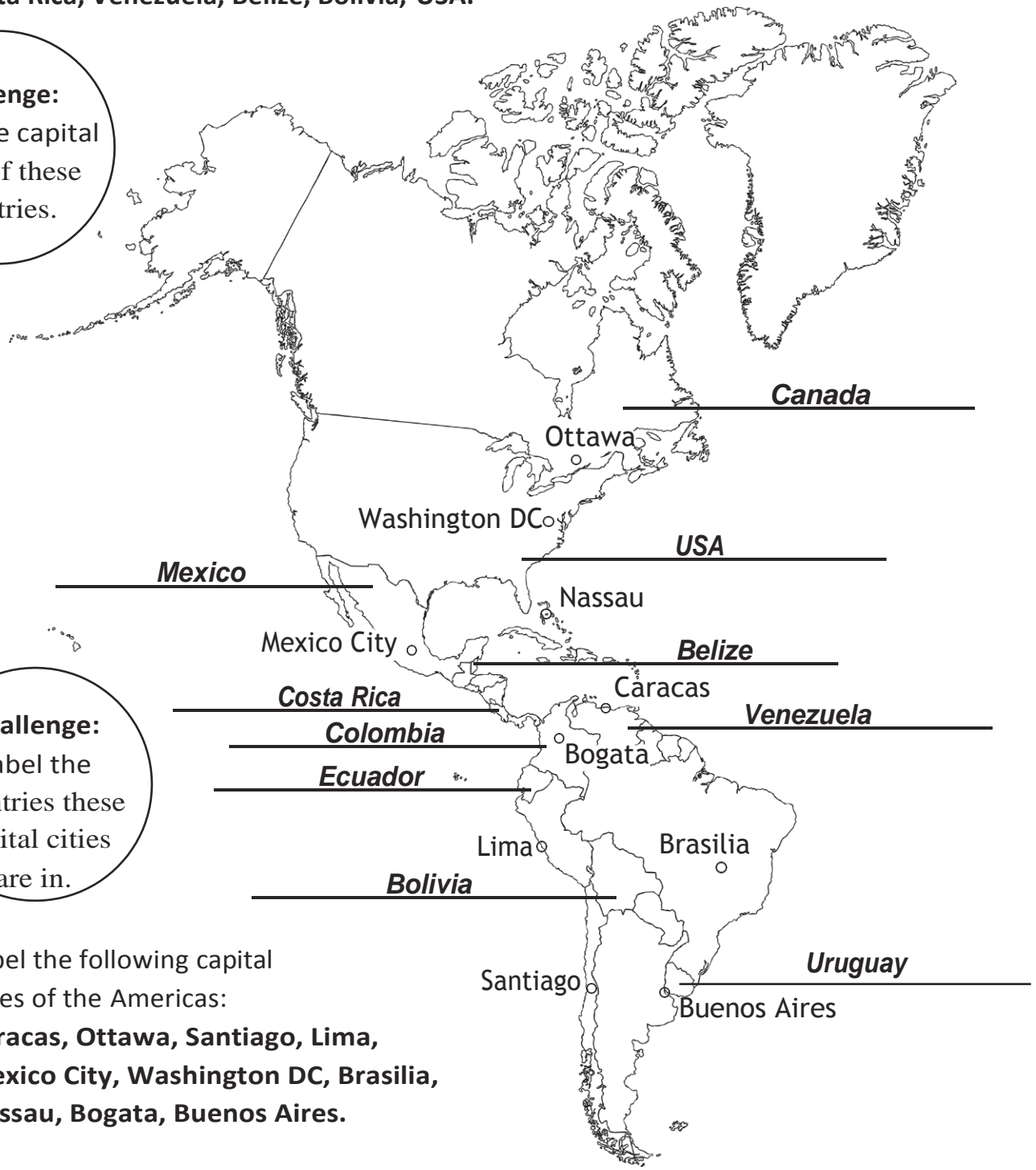

Label the following countries of the Americas:
   Uruguay, Canada, Mexico, Colombia, Ecuador, Costa Rica, Venezuela, Belize, Bolivia, USA.

Challenge: Label the capital cities of these countries.

Challenge: Label the countries these capital cities are in.

2. Label the following capital cities of the Americas:
   Caracas, Ottawa, Santiago, Lima, Mexico City, Washington DC, Brasilia, Nassau, Bogata, Buenos Aires.

Map of the Americas

I can identify the countries of North and South America.

I can identify the capital city of a country.

1.

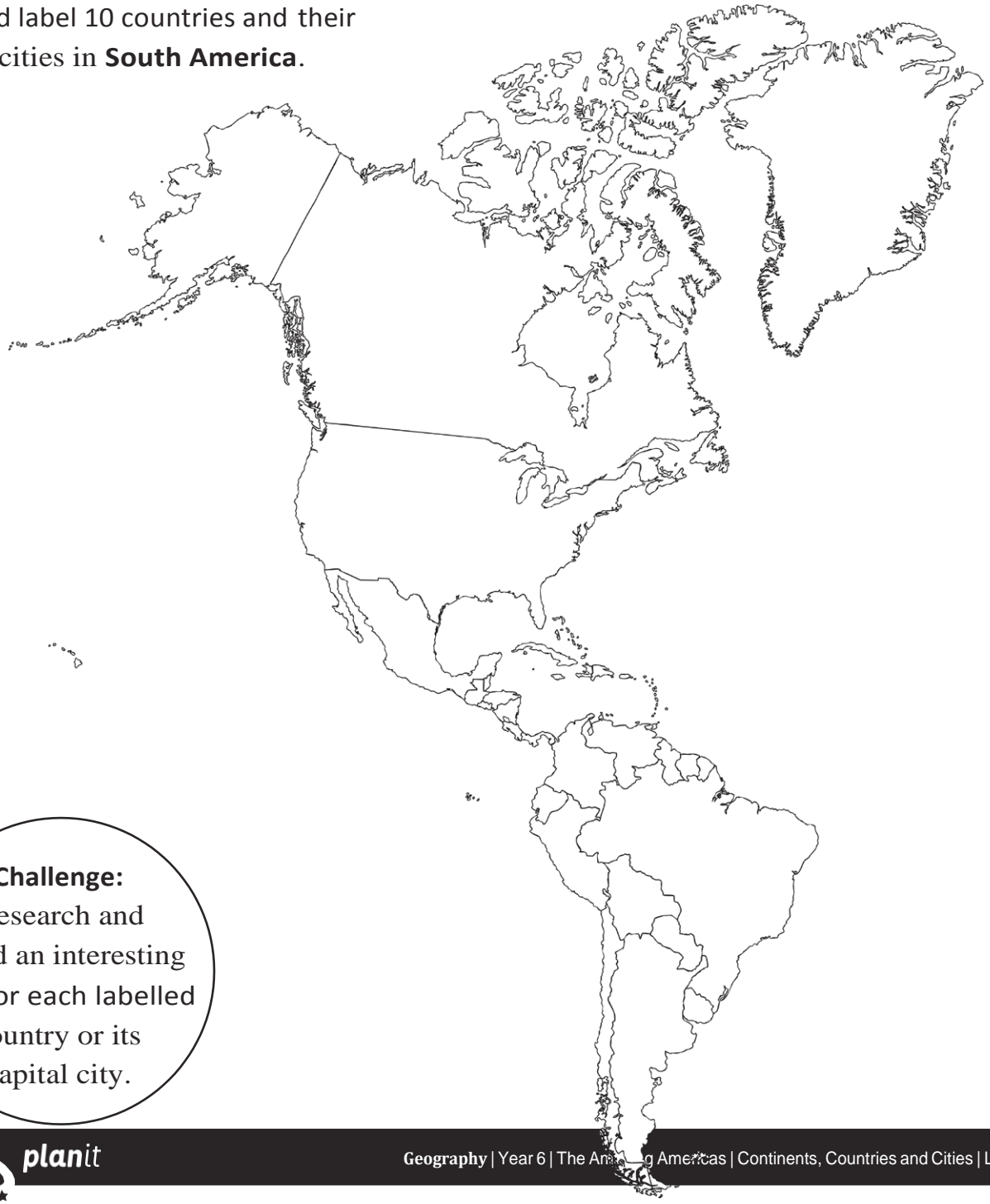

Find and label 10 countries and their capital cities in **North America**.
2. Find and label 10 countries and their capital cities in **South America**.

Challenge:
Research and record an interesting fact for each labelled country or its capital city.

Map of the Americas